Year 2 Maths Activity Mat

Section 1

Find the missing numbers:

70 + ☐ = 100

☐ + 80 = 100

Section 2

What's my number?

? ? ? ?

I have 2 digits.

My tens digit is the same as 6 - 3.

My ones digit is odd, and is one less than 8.

☐

Section 3

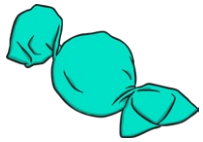

I have 16 sweets. I share them between my 2 friends. How many will they each have?

☐

Section 4

Make 14p using the fewest number of coins.

☐

Section 5

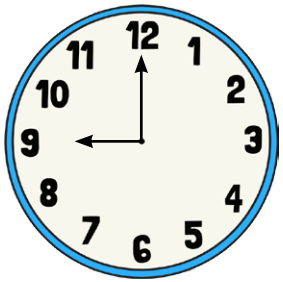

What time is the clock showing?

☐

Section 6

Write these words in numbers:

sixteen = ☐

forty-one = ☐

twenty-two = ☐

eleven = ☐

Section 7

Write down 2 facts about circles.

.....

.....

.....

.....

.....

Section 8

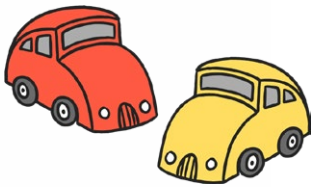

I have 14 toy cars. I give half of them to my brother. How many do I have left?

☐

Year 2 Maths Activity Mat: 1

Answers

Section 1

Find the missing numbers:

70 + **30** = 100

20 + 80 = 100

Section 2

What's my number?

? ? ? ?

I have 2 digits.

My tens digit is the same as 6 - 3.

My ones digit is odd, and is one less than 8.

37

Section 3

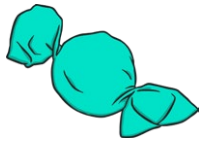

I have 16 sweets. I share them between my 2 friends. How many will they each have?

8

Section 4

Make 14p using the fewest number of coins.

10p, 2p, 2p

Section 5

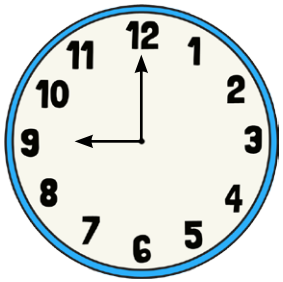

What time is the clock showing?

9 o'clock

Section 6

Write these words in numbers:

sixteen = **16**

forty-one = **41**

twenty-two = **22**

eleven = **11**

Section 7

Write down 2 facts about circles.

Accept any two accurate facts about circles e.g. they have one curved side; they have no corners.

Section 8

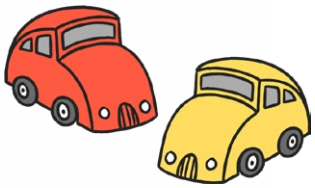

I have 14 toy cars. I give half of them to my brother. How many do I have left?

7

Year 2 Maths Activity Mat

Section 1

Find the missing numbers:

25 + ☐ = 100

☐ + 52 = 100

Section 2

What's my number?

? ? ? ?

I have 2 digits.

I am even.

My tens digit is half of 16.

My ones digit is between 3 and 6.

Section 3

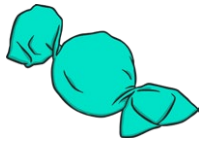

I have 42 sweets and I share them between my 2 friends. How many will they each have?

Section 4

Make £2.30 using the fewest number of coins.

Section 5

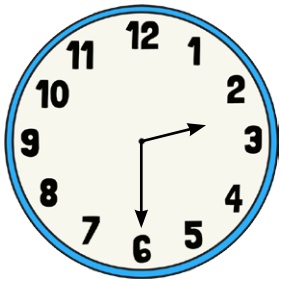

What time is the clock showing?

Section 6

Write these numbers in words:

251

.....

310

.....

446

.....

Section 7

Write down 2 facts about triangles.

.....

.....

.....

.....

.....

Section 8

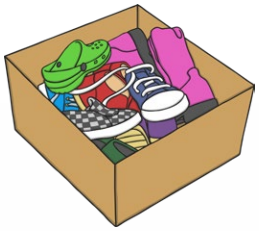

I have 12 shoes. I want to put each pair into its own box. How many boxes will I need?

Year 2 Maths Activity Mat: 1

Answers

Section 1

Find the missing numbers:

25 + **75** = 100

48 + 52 = 100

Section 2

What's my number?

? ? ? ?

I have 2 digits.

I am even.

My tens digit is half of 16.

My ones digit is between 3 and 6.

84

Section 3

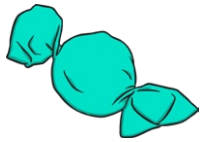

I have 42 sweets and I share them between my 2 friends. How many will they each have?

21

Section 4

Make £2.30 using the fewest number of coins.

£2, 20p, 10p

Section 5

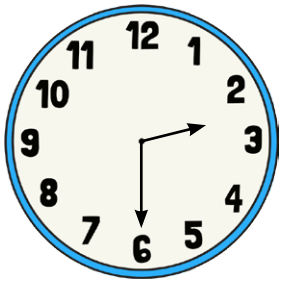

What time is the clock showing?

2.30/half past 2

Section 6

Write these numbers in words:

251

Two hundred and fifty-one

310

Three hundred and ten

446

Four hundred and forty-six

Section 7

Write down 2 facts about triangles.

Accept any 2 accurate facts

about triangles

e.g. they have 3 corners;

they have 3 sides

Section 8

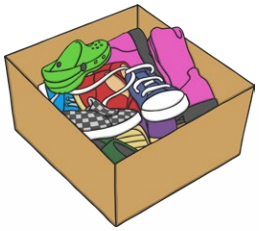

I have 12 shoes. I want to put each pair into its own box. How many boxes will I need?

6

Year 2 Maths Activity Mat

Section 1

Find the missing numbers:

33 + 29 = 45 + ☐

☐ + 27 = 43 + 12

Section 2

What's my number?

? ? ? ?

I have 3 digits.

I am even.

My tens digit is the same as 16 ÷ 4.

My ones digit is the same as 2 x 4.

My hundreds digit is the same as 30 ÷ 5.

☐

Section 3

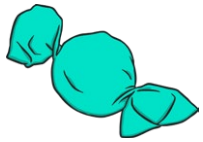

I have 36 sweets. I share them between my 2 friends. How many will they each have?

☐

Section 4

Make £3.78 using the fewest number of coins.

Section 5

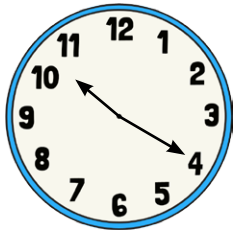

What time is the clock showing?

☐

Section 6

Write these numbers in words:

534

.....

302

.....

Now write these words in numbers:

Six hundred and twenty-one

.....

Section 7

Write down 3 facts about rectangles.

.....

.....

.....

.....

.....

Section 8

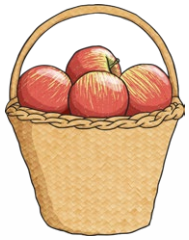

A shopkeeper puts 6 apples in one basket. How many baskets will he need for 20 apples?

☐

Year 2 Maths Activity Mat: 1

Answers

Section 1

Find the missing numbers:

33 + 29 = 45 + **17**

28 + 27 = 43 + 12

Section 2

What's my number?

? ? ? ?

I have 3 digits.

I am even.

My tens digit is the same as 16 ÷ 4.

My ones digit is the same as 2 x 4.

My hundreds digit is the same as 30 ÷ 5.

648

Section 3

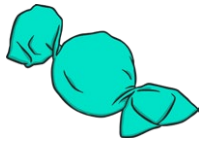

I have 36 sweets. I share them between my 2 friends. How many will they each have?

18

Section 4

Make £3.78 using the fewest number of coins.

£2, £1, 50p, 20p, 5p, 2p, 1p

Section 5

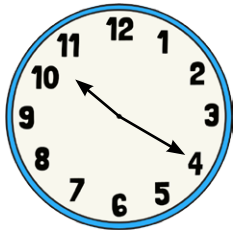

What time is the clock showing?

10:20/twenty past 10

Section 6

Write these numbers in words:

534

Five hundred and thirty-four

302

Three hundred and two

Now write these words in numbers:

Six hundred and twenty-one

621

Section 7

Write down 3 facts about rectangles.

Accept any 3 accurate facts

about rectangles

e.g they have 4 right angles; they have

no curved edges, they have 2 short sides

and 2 long sides.

Section 8

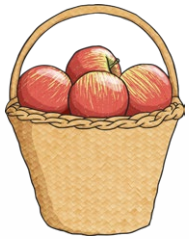

A shopkeeper puts 6 apples in one basket. How many baskets will he need for 20 apples?

4